Geography

Marvellous Maps

Compass Points

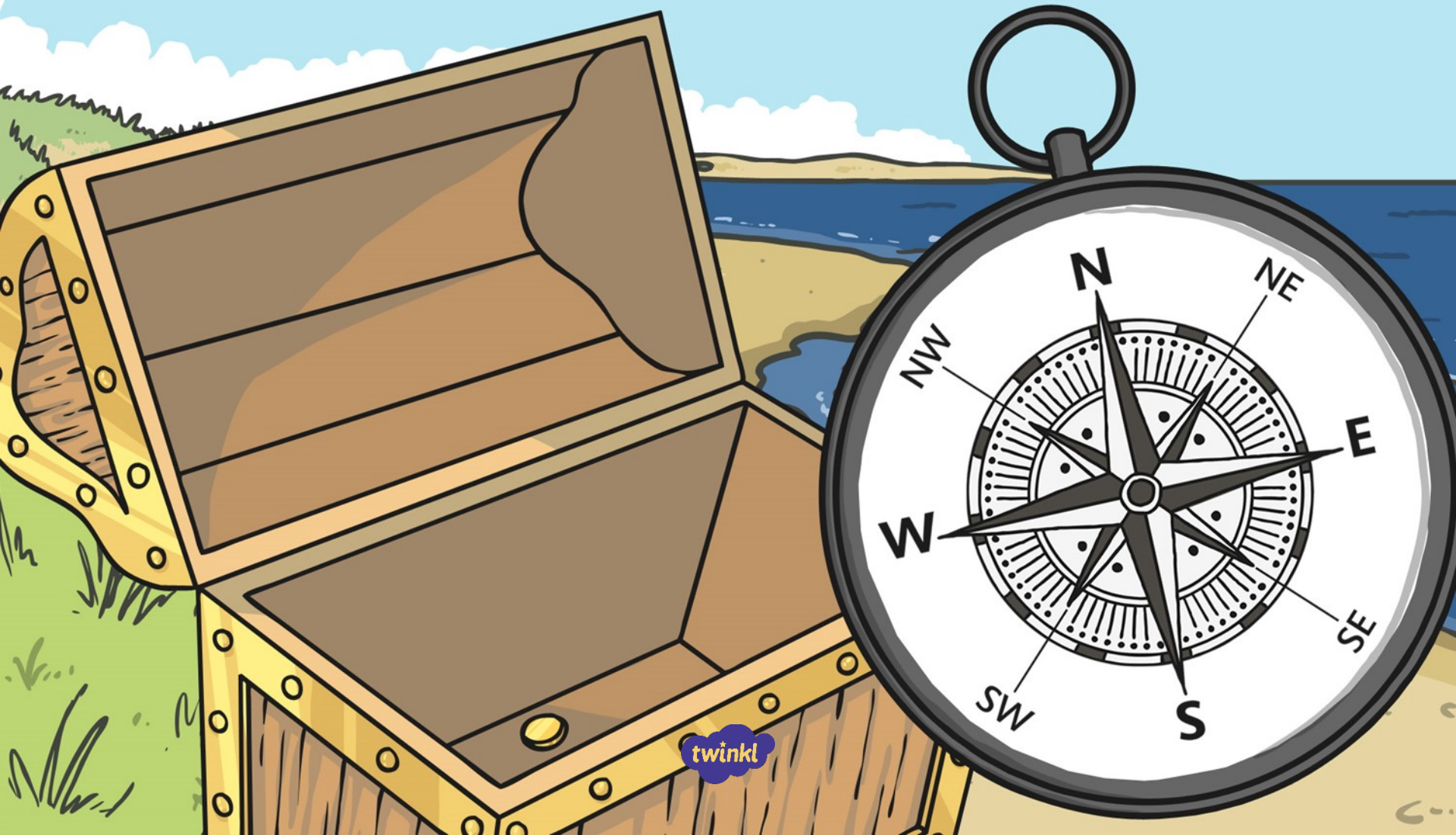

twinkl

Aim

- I can use the eight compass points to describe routes on a map.

Success Criteria

- I can tell you the eight compass points.
- I can follow directions using the eight compass points.
- I can give directions using the eight compass points.

twinkl.co.uk

Where Shall We Go?

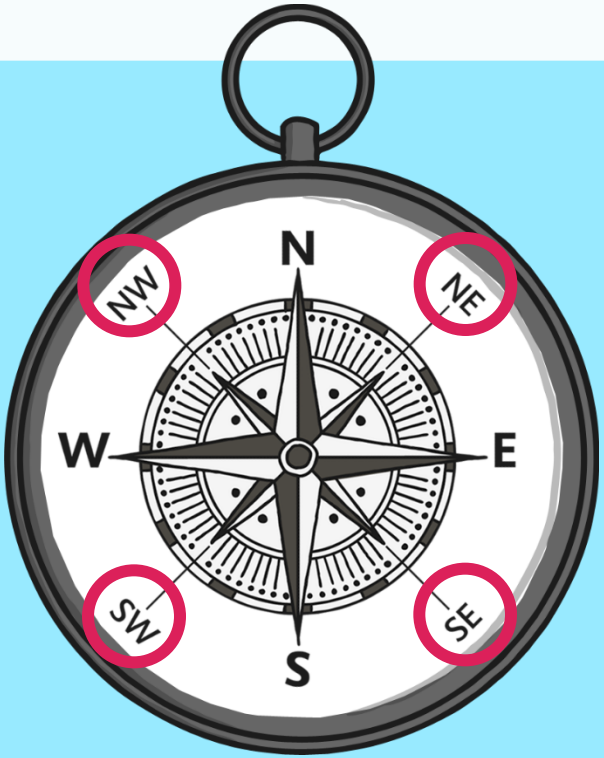

Whole Class

Can you explain how each point got its name?

twinkl.co.uk

Where Shall We Go?

Whole Class

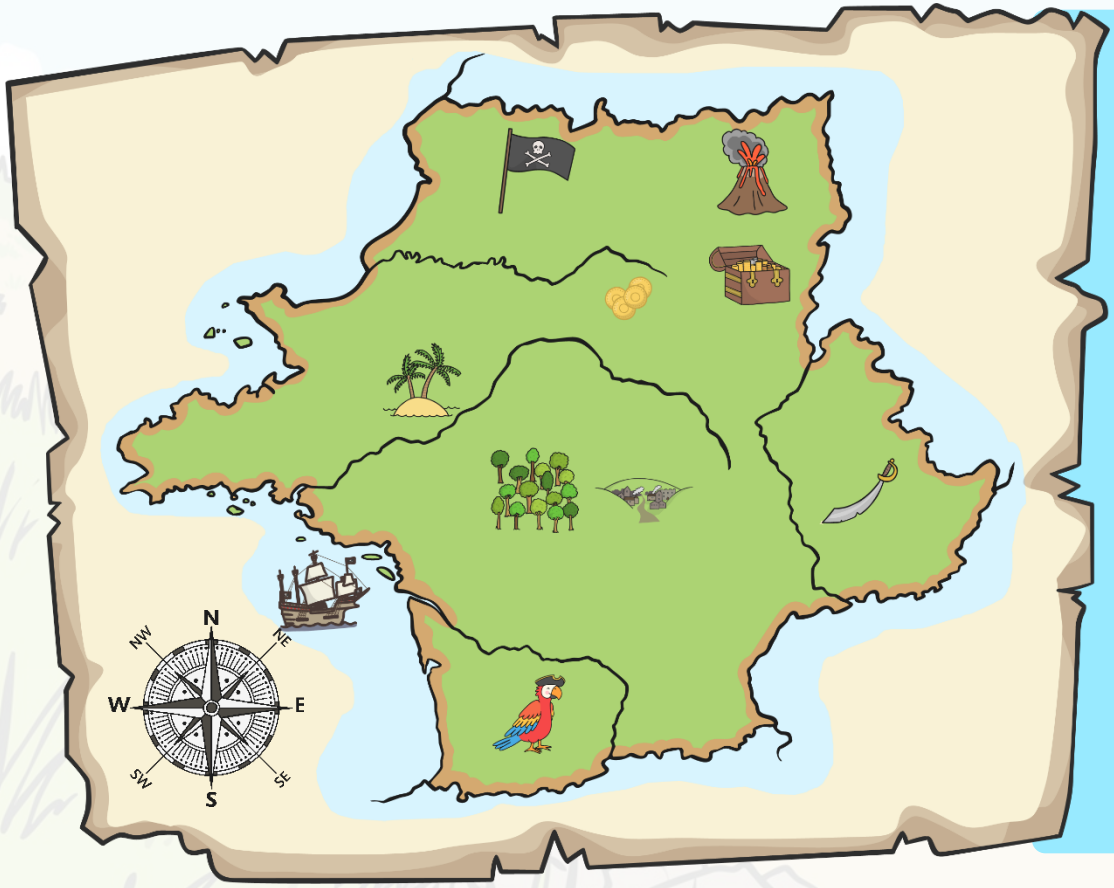

What direction would you travel to get from the treasure to the forest?

What direction would you travel to get from the coins to the volcano?

What direction would you travel to get from the cutlass to the coins and then to the palm trees?

twinkl.co.uk

Giving Directions

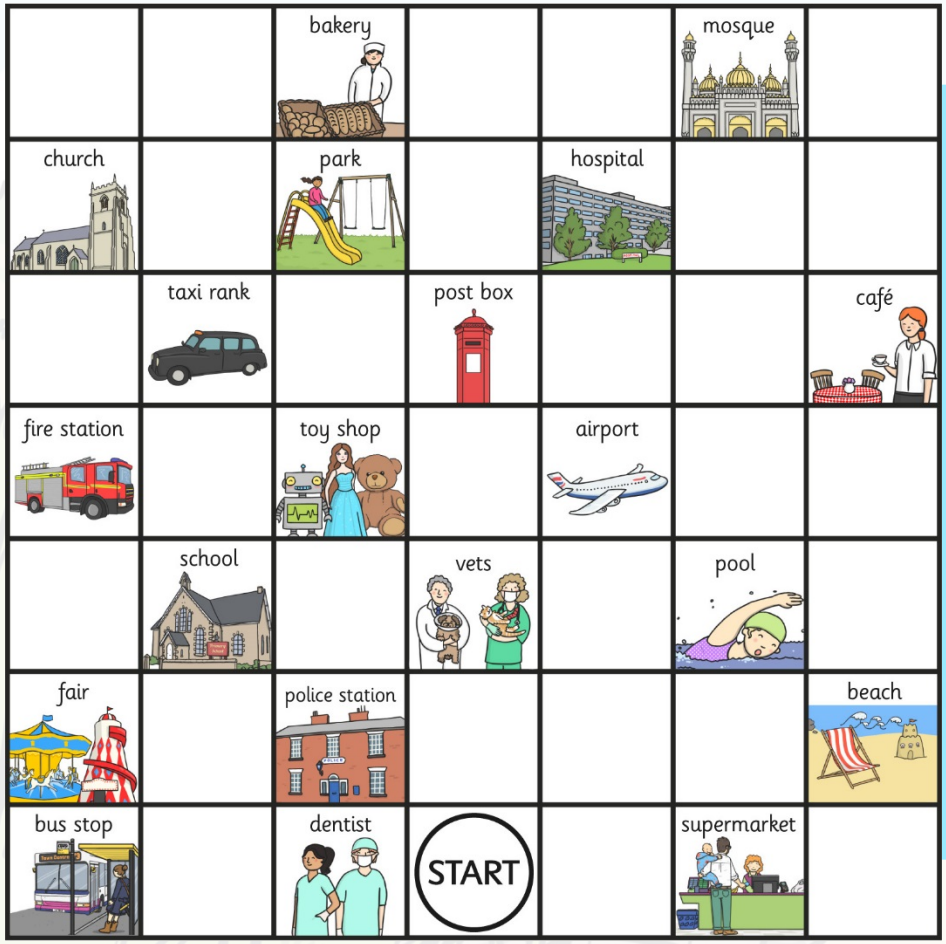

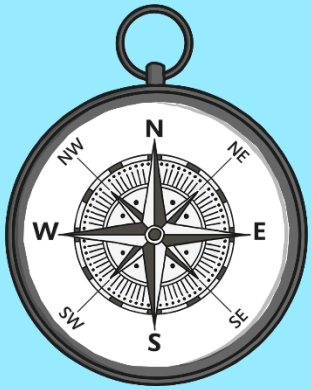

Now it's your turn!

Use your map to give directions between two (or more!) places.

Try to give the most direct route.

twinkl.co.uk

Aim

- I can use the eight compass points to describe routes on a map.

Success Criteria

- I can tell you the eight compass points.
- I can follow directions using the eight compass points.
- I can give directions using the eight compass points.

twinkl.co.uk

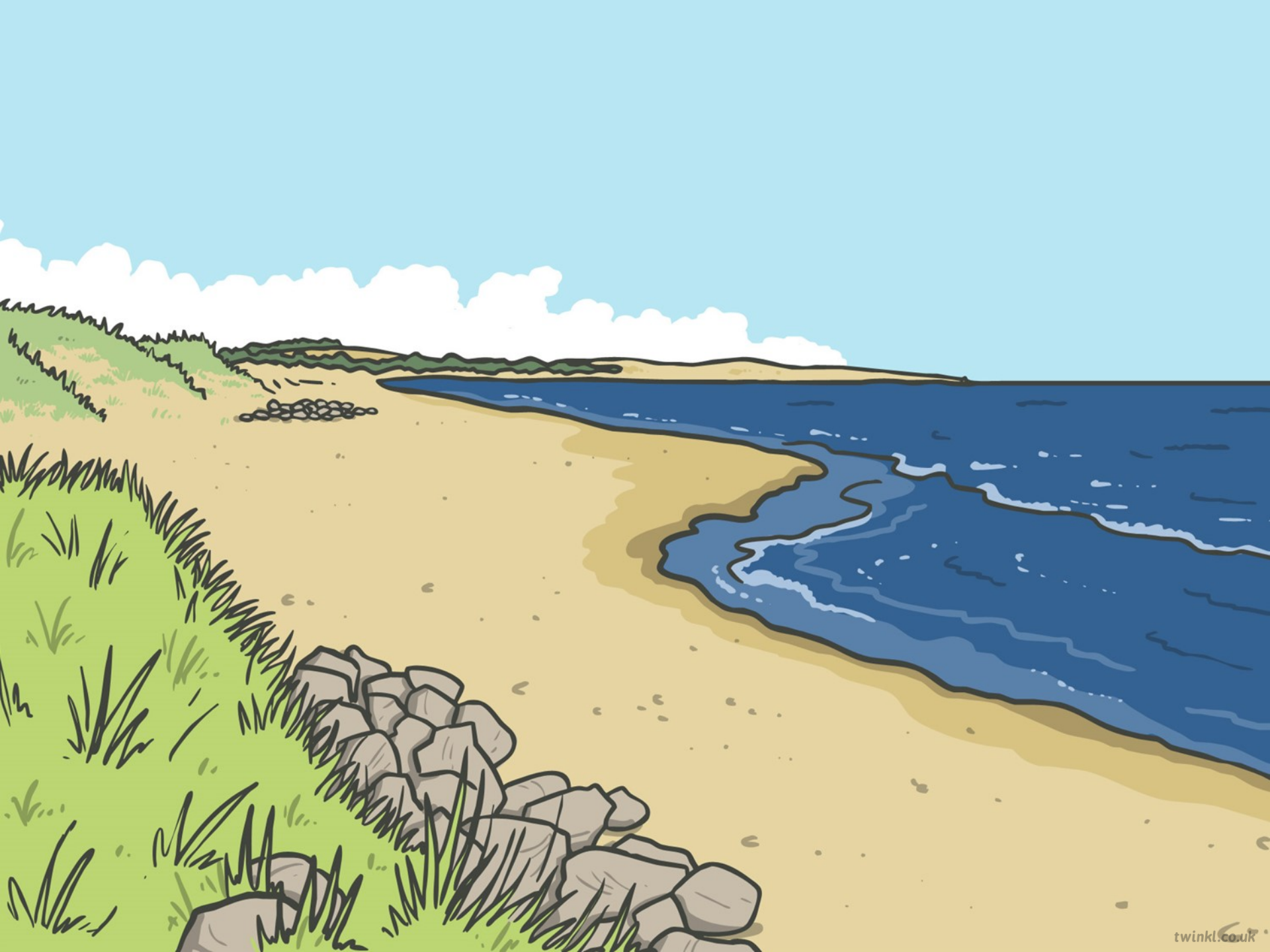
twinkl.co.uk